Mixed Hours & Half Hours

Math

Name _____ Class _____ Date _____

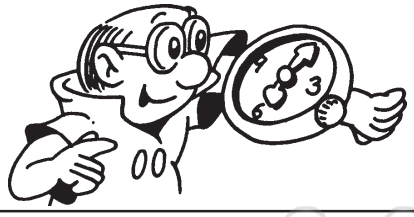

- **What times are showing on these clocks?**

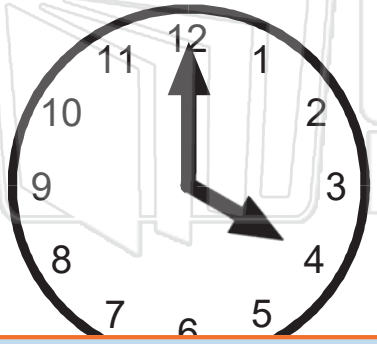

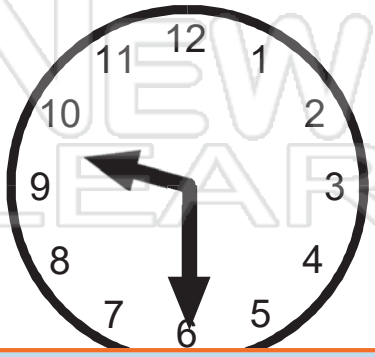

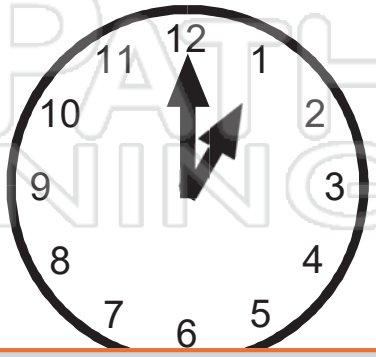

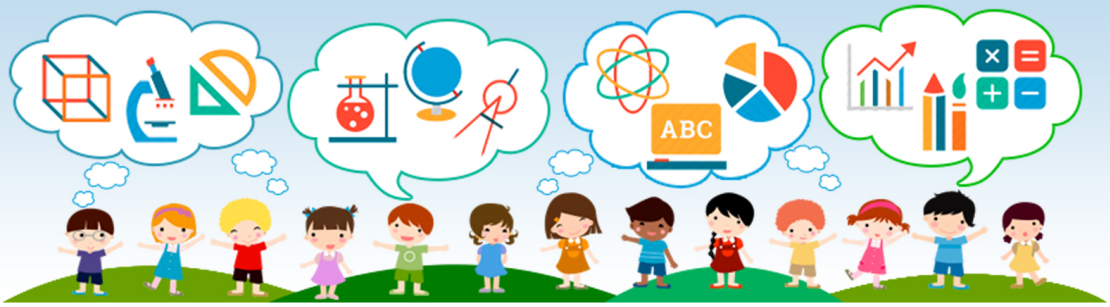

PREVIEW

Please Sign In or Sign Up to download the printable version of this worksheet

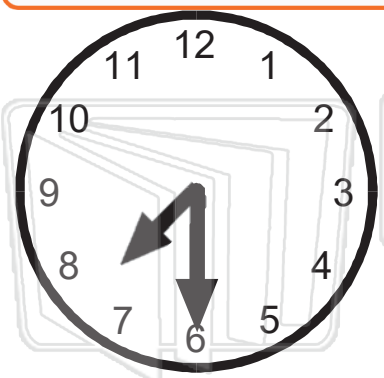

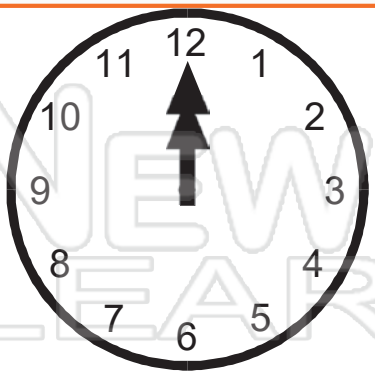

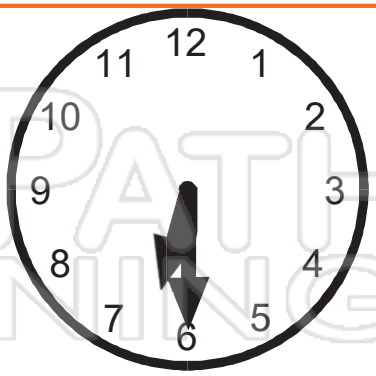

▸ _____ ▸ _____ ▸ _____

© Copyright NewPath Learning. All Rights Reserved. Permission is granted for the purchaser to make copies for non-commercial educational purposes only. Visit us at www.newpathworksheets.com

Mixed Hours & Half Hours

Math

Name _____ Class _____ Date _____

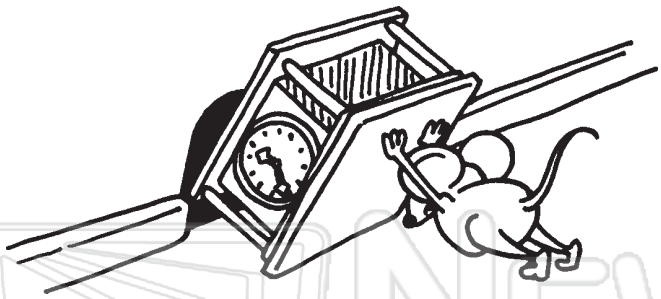

- **Draw these times on the clock faces.**

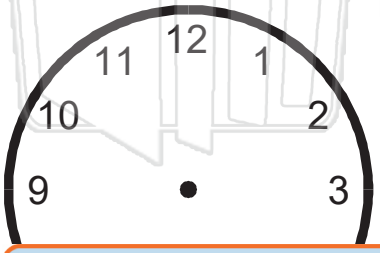

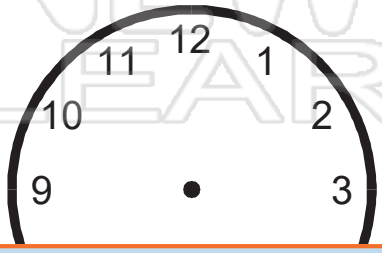

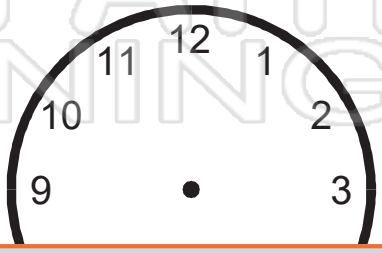

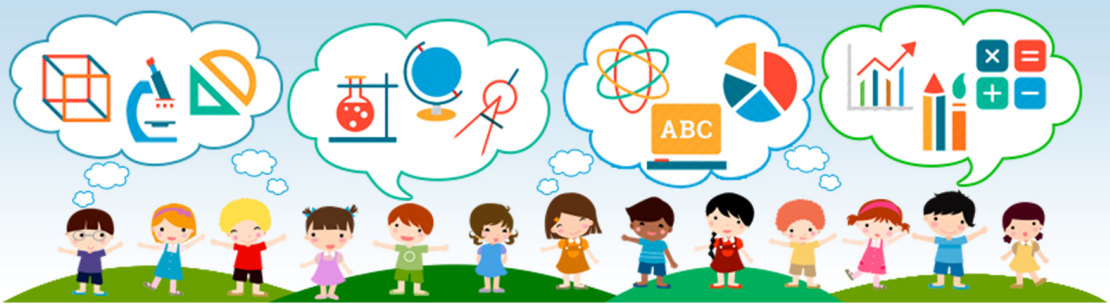

PREVIEW

Please Sign In or Sign Up to download the printable version of this worksheet

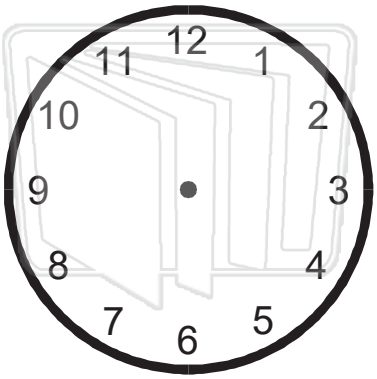

▸ half past 4

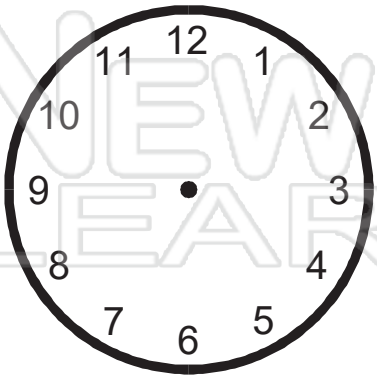

▸ 11:30

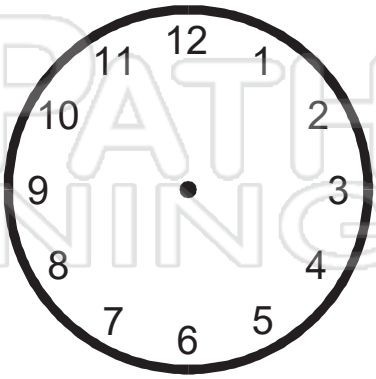

▸ half past 7

© Copyright NewPath Learning. All Rights Reserved. Permission is granted for the purchaser to make copies for non-commercial educational purposes only. Visit us at www.newpathworksheets.com

Mixed Hours & Half Hours

Math

Name _____ Class _____ Date _____

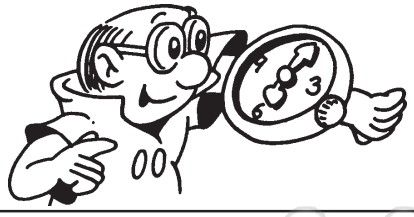

- **What times are showing on these clocks?**

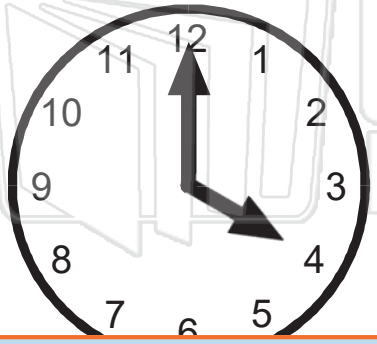

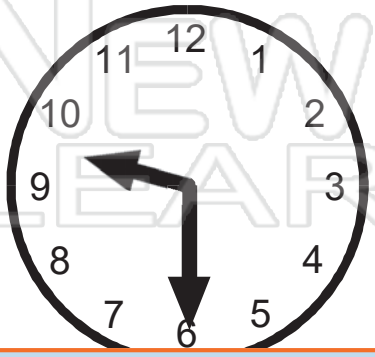

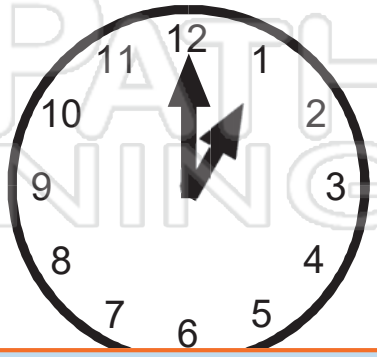

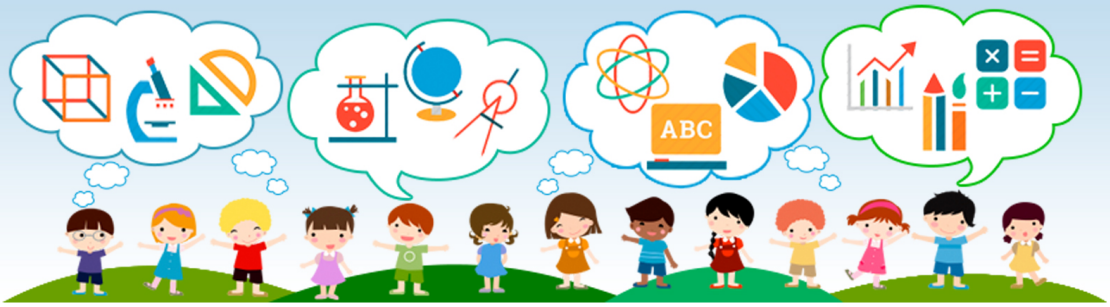

PREVIEW

Please Sign In or Sign Up to download the printable version of this worksheet

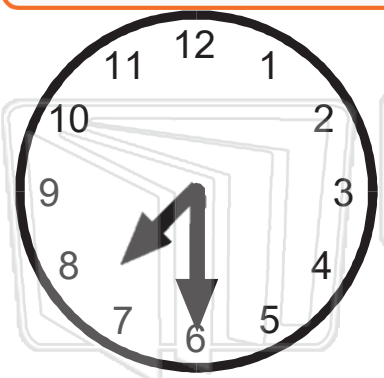

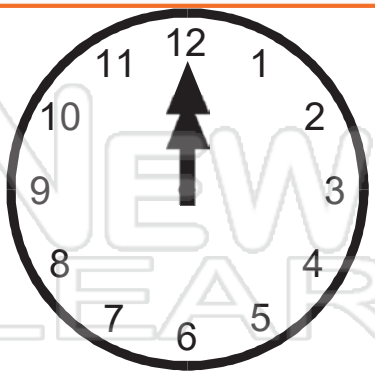

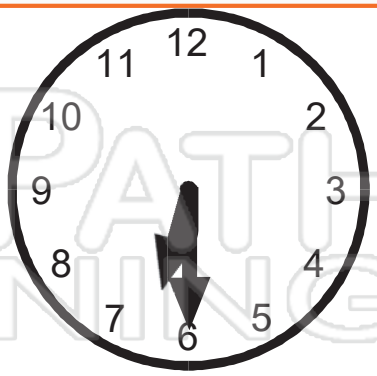

▸ 7:30 _____ ▸ 12:00 _____ ▸ 6:30 _____

© Copyright NewPath Learning. All Rights Reserved. Permission is granted for the purchaser to make copies for non-commercial educational purposes only. Visit us at www.newpathworksheets.com

Mixed Hours & Half Hours

Math

Name _____ Class _____ Date _____

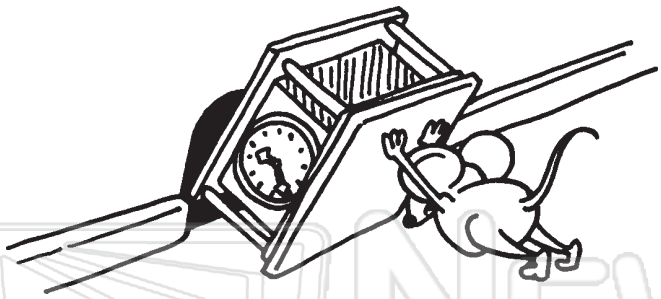

- **Draw these times on the clock faces.**

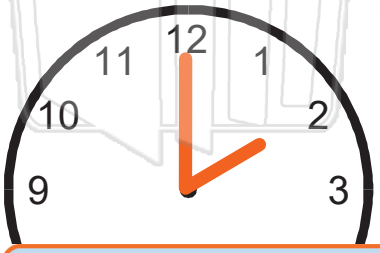

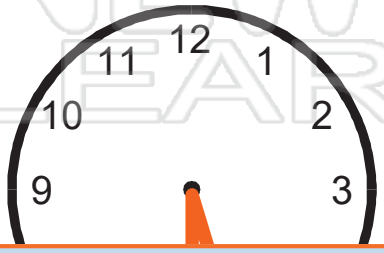

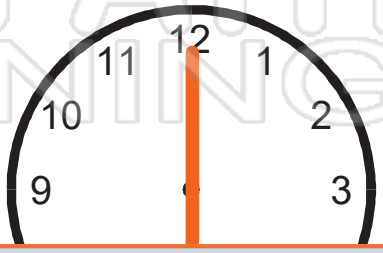

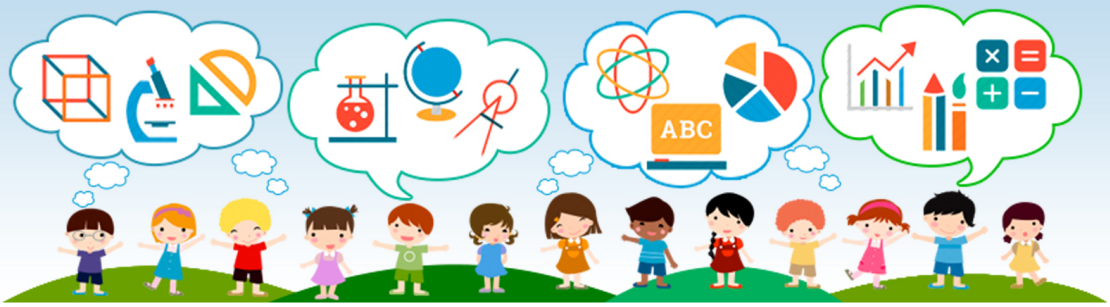

PREVIEW

Please Sign In or Sign Up to download the printable version of this worksheet

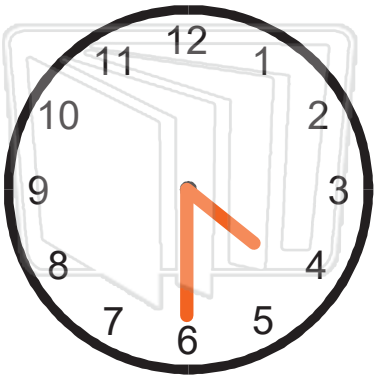

▸ half past 4

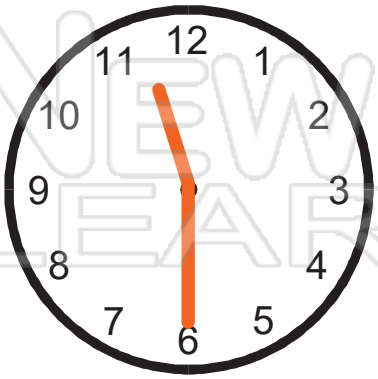

▸ 11:30

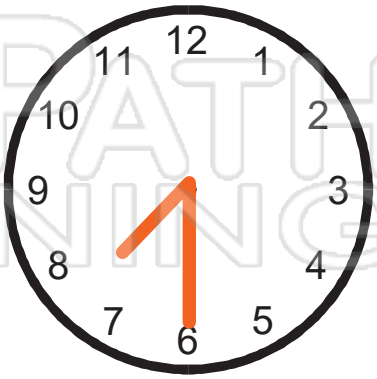

▸ half past 7

© Copyright NewPath Learning. All Rights Reserved. Permission is granted for the purchaser to make copies for non-commercial educational purposes only. Visit us at www.newpathworksheets.com