Subtraction Counters

Math

Name _____ Class _____ Date _____

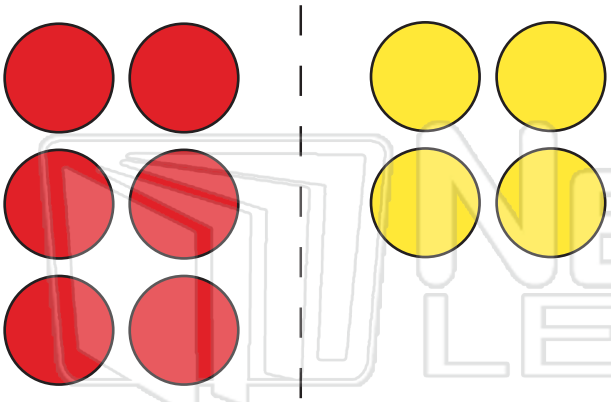

How many yellow counters are there? Cross off the same amount of red counters to find the difference. Complete the number sentence.

a.

_____ - _____ = _____

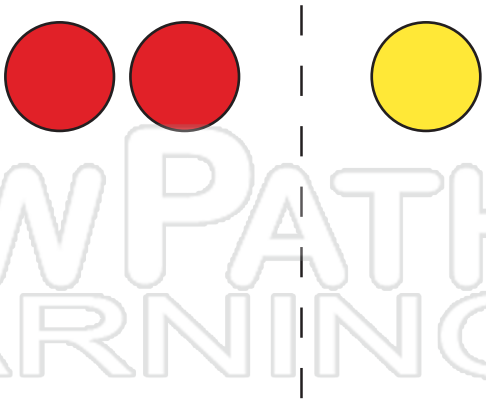

d.

_____ - _____ = _____

b.

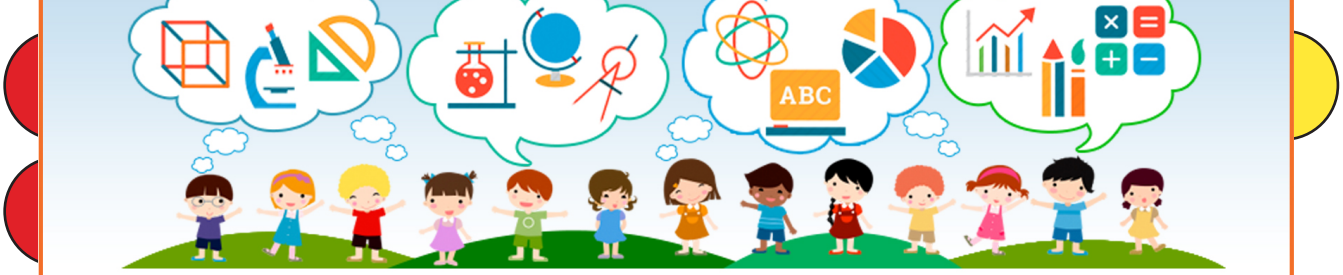

PREVIEW

Please Sign In or Sign Up to download the printable version of this worksheet

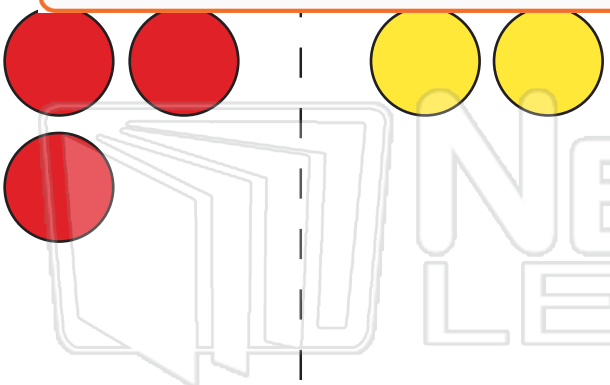

c.

_____ - _____ = _____

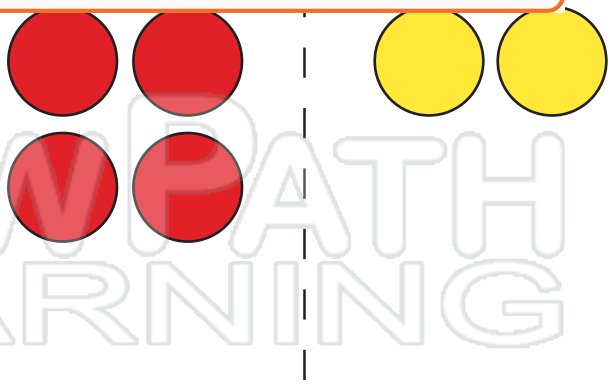

f.

_____ - _____ = _____

© Copyright NewPath Learning. All Rights Reserved. Permission is granted for the purchaser to make copies for non-commercial educational purposes only. Visit us at www.newpathworksheets.com

Subtraction Counters

Math

Name _____ Class _____ Date _____

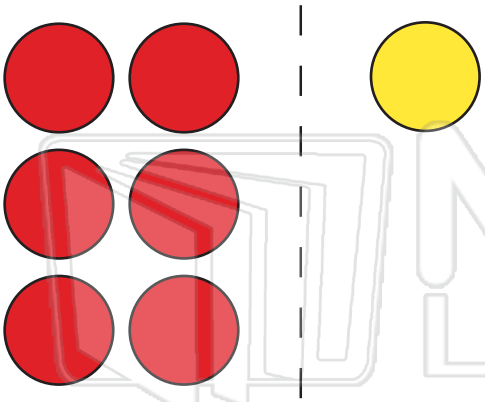

How many yellow counters are there? Cross off the same amount of red counters to find the difference. Complete the number sentence.

a.

_____ - _____ = _____

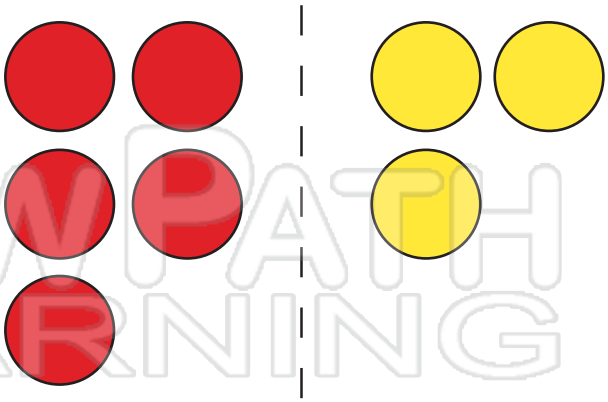

d.

_____ - _____ = _____

b.

_____ - _____ = _____

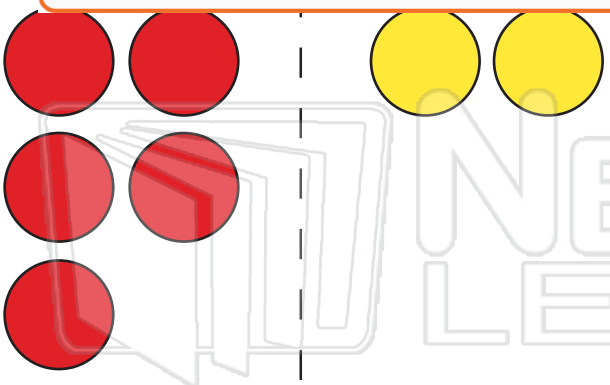

c.

_____ - _____ = _____

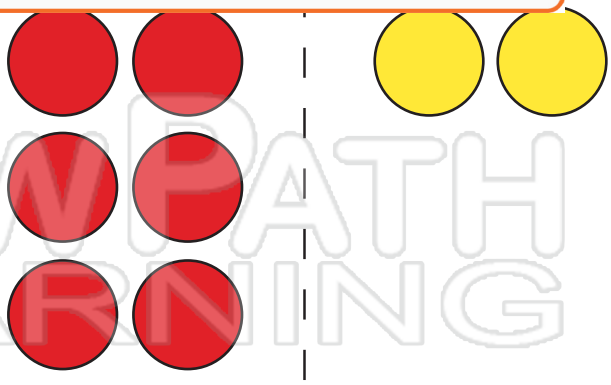

f.

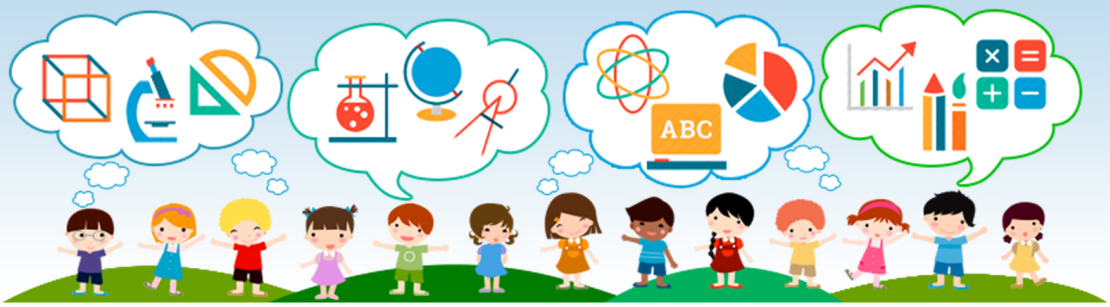

_____ - _____ = _____

PREVIEW

Please Sign In or Sign Up to download the printable version of this worksheet

© Copyright NewPath Learning. All Rights Reserved. Permission is granted for the purchaser to make copies for non-commercial educational purposes only. Visit us at www.newpathworksheets.com

Subtraction Counters

Math

Name _____ Class _____ Date _____

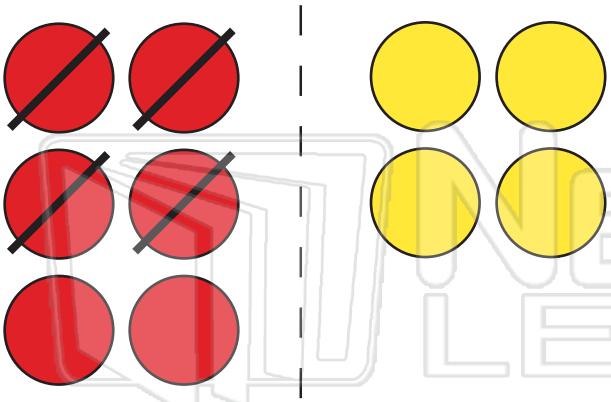

How many yellow counters are there? Cross off the same amount of red counters to find the difference. Complete the number sentence.

a. 6 - 4 = 2

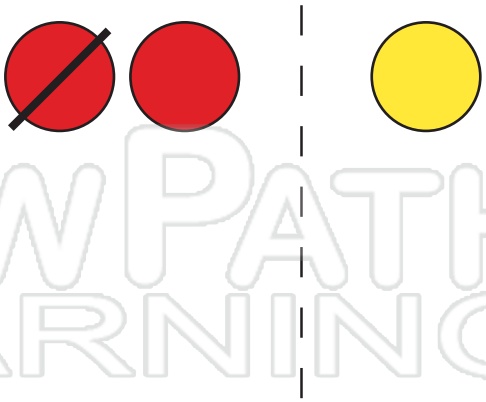

d. 2 - 1 = 1

b.

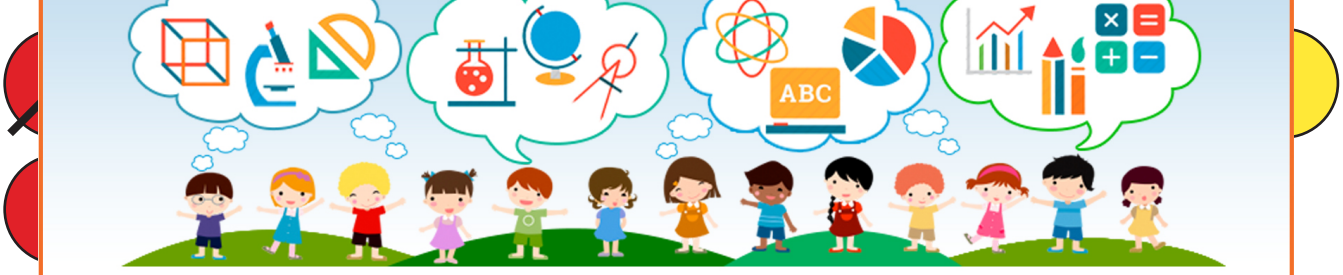

PREVIEW

Please Sign In or Sign Up to download the printable version of this worksheet

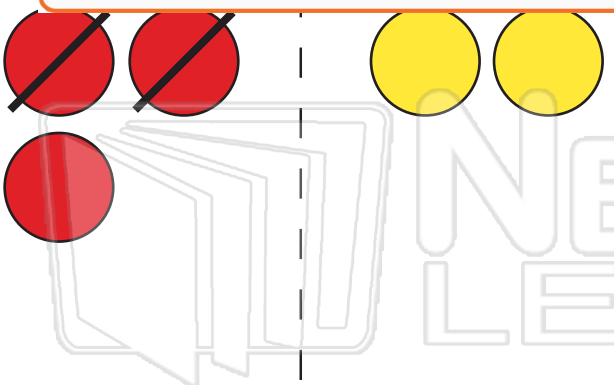

c. 3 - 2 = 1

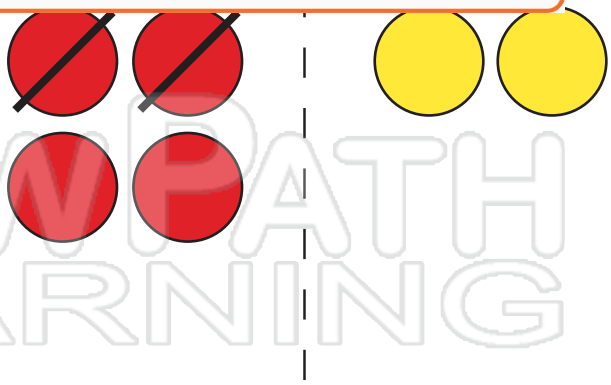

f. 4 - 2 = 2

© Copyright NewPath Learning. All Rights Reserved. Permission is granted for the purchaser to make copies for non-commercial educational purposes only. Visit us at www.newpathworksheets.com

Subtraction Counters

Math

Name _____ Class _____ Date _____

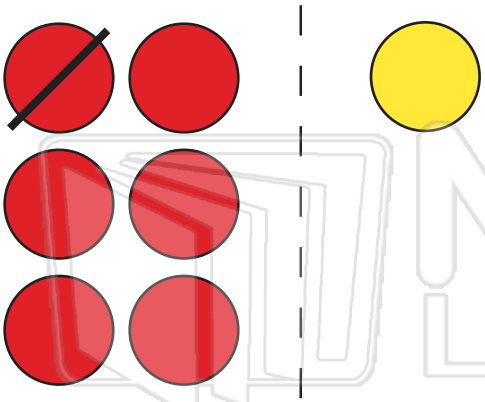

How many yellow counters are there? Cross off the same amount of red counters to find the difference. Complete the number sentence.

a.

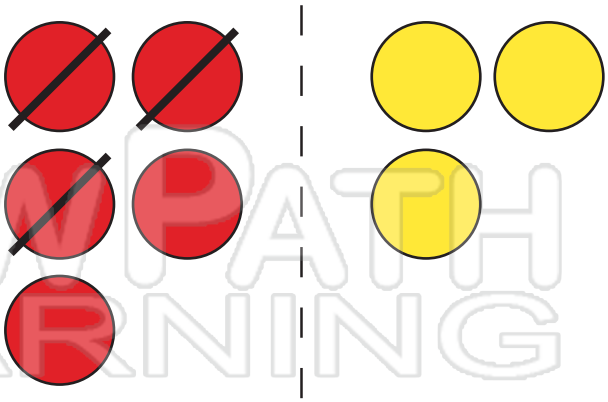

6 - 1 = 5

d. 5 - 3 = 2

b.

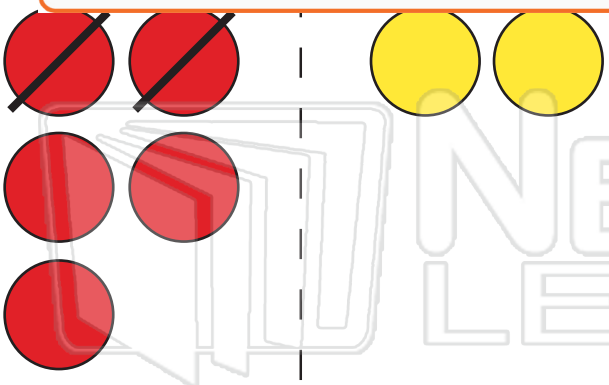

c.

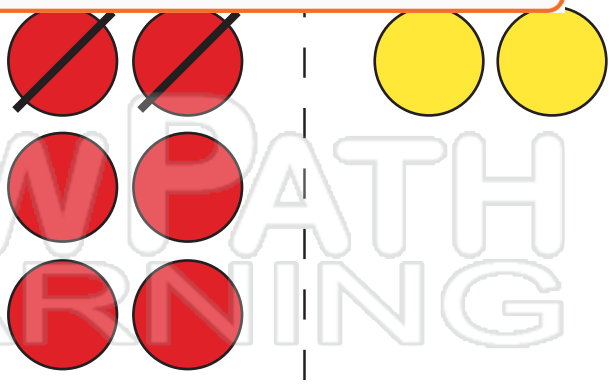

5 - 2 = 3

f.

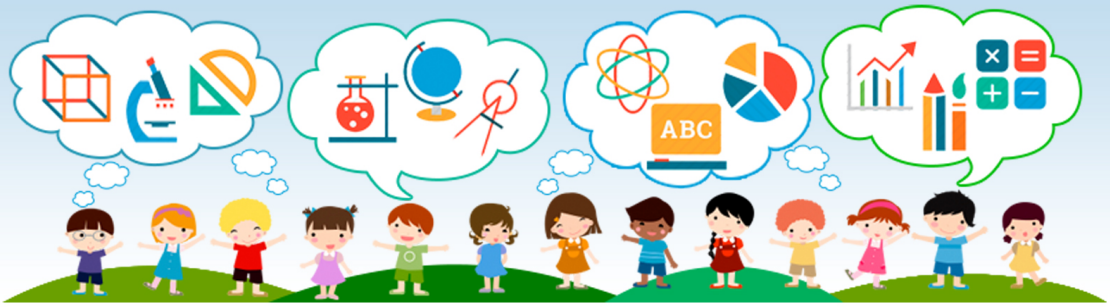

6 - 2 = 4

PREVIEW

Please Sign In or Sign Up to download the printable version of this worksheet

© Copyright NewPath Learning. All Rights Reserved. Permission is granted for the purchaser to make copies for non-commercial educational purposes only. Visit us at www.newpathworksheets.com