Supplementary angles

Math

Name _____ Class _____ Date _____

Supplementary angles are adjacent angles that add up to **180º**. Find the supplement to each of these angles.

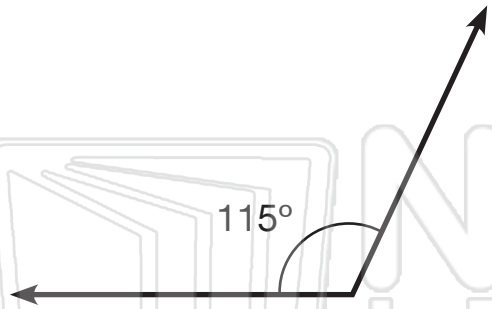

supplementary angle = _____

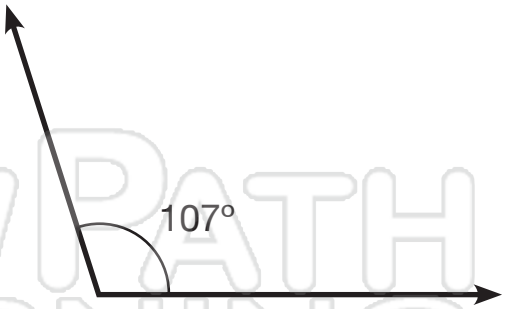

supplementary angle = _____

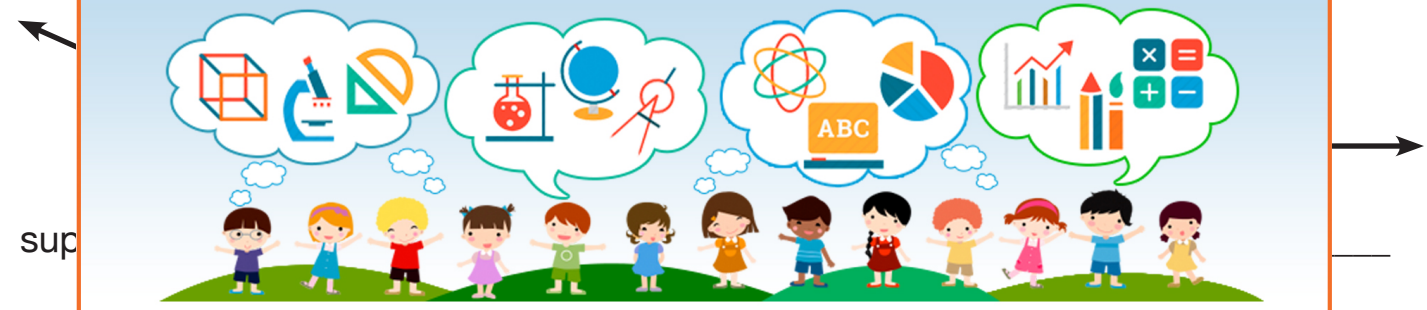

PREVIEW

Please Sign In or Sign Up to download the printable version of this worksheet

supplementary angle = _____

supplementary angle = _____

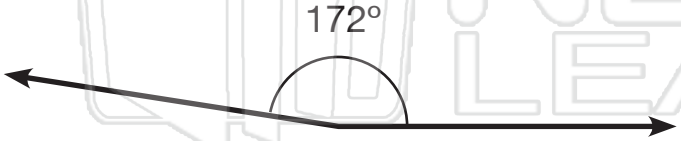

supplementary angle = _____

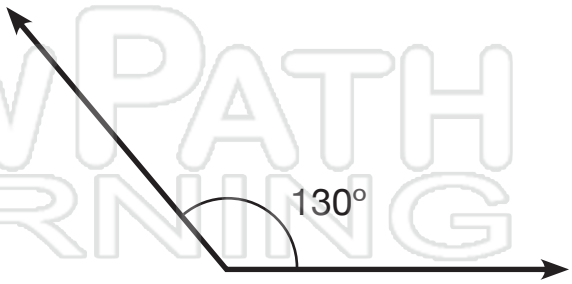

supplementary angle = _____

© Copyright NewPath Learning. All Rights Reserved. Permission is granted for the purchaser to make copies for non-commercial educational purposes only. Visit us at www.newpathworksheets.com

Supplementary angles

Math

Name _____ Class _____ Date _____

Supplementary angles are adjacent angles that add up to **180º**. Find the supplement to each of these angles.

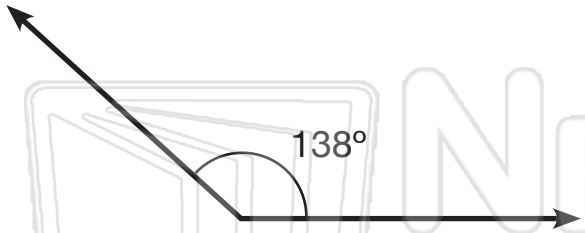

supplementary angle = _____

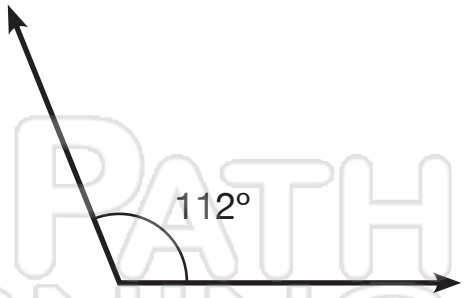

supplementary angle = _____

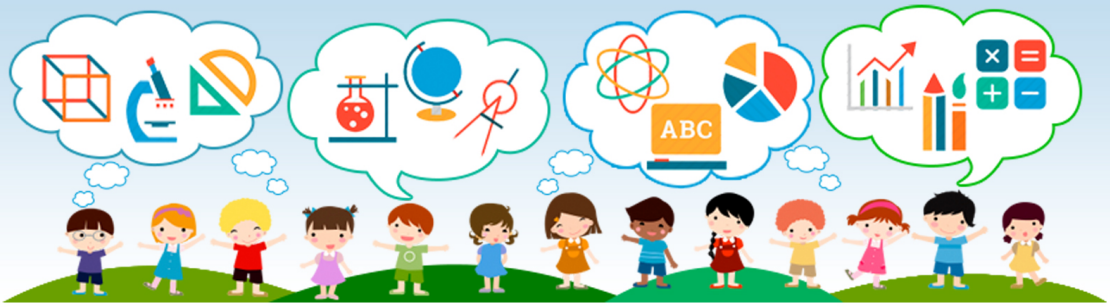

PREVIEW

Please Sign In or Sign Up to download the printable version of this worksheet

supplementary angle = _____

supplementary angle = _____

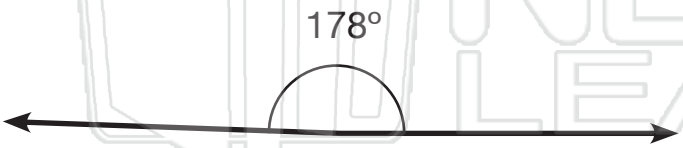

supplementary angle = _____

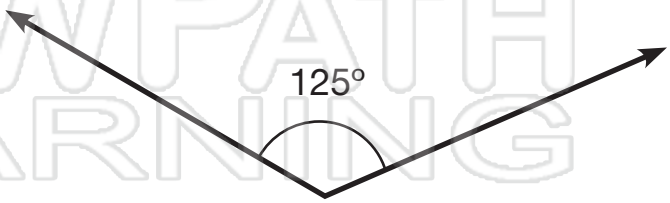

supplementary angle = _____

© Copyright NewPath Learning. All Rights Reserved. Permission is granted for the purchaser to make copies for non-commercial educational purposes only. Visit us at www.newpathworksheets.com

Supplementary angles

Math

Name _____ Class _____ Date _____

Supplementary angles are adjacent angles that add up to **180º**. Find the supplement to each of these angles.

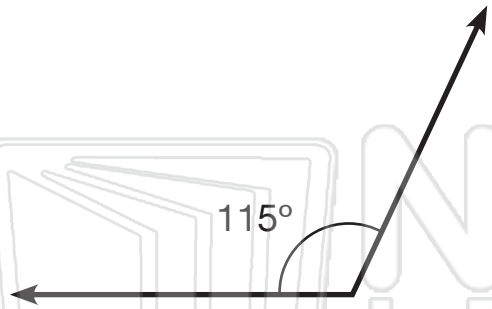

supplementary angle = 65º

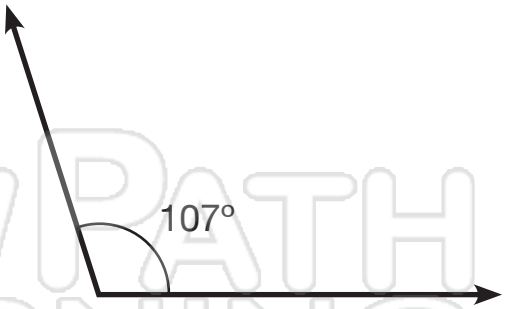

supplementary angle = 73º

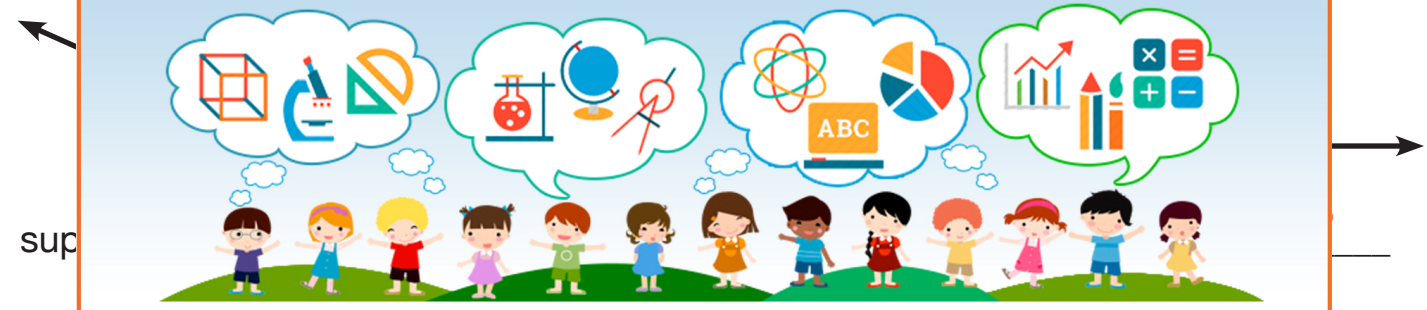

sup

PREVIEW

Please Sign In or Sign Up to download the printable version of this worksheet

supplementary angle = 52º

supplementary angle = 35º

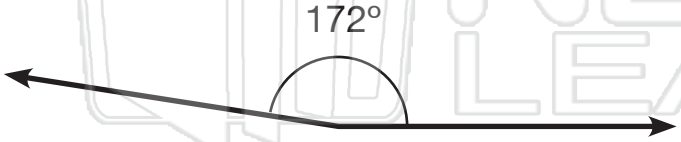

supplementary angle = 8º

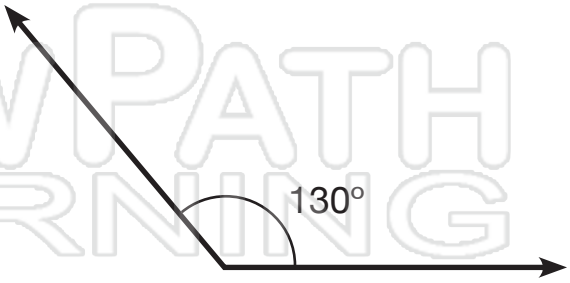

supplementary angle = 50º

© Copyright NewPath Learning. All Rights Reserved. Permission is granted for the purchaser to make copies for non-commercial educational purposes only. Visit us at www.newpathworksheets.com

Supplementary angles

Math

Name _____ Class _____ Date _____

Supplementary angles are adjacent angles that add up to **180º**. Find the supplement to each of these angles.

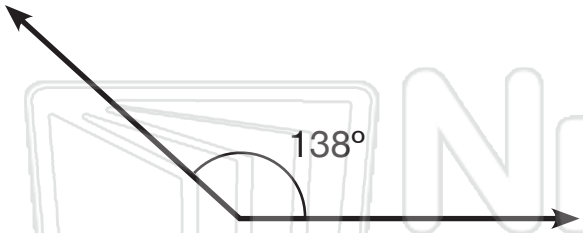

supplementary angle = 42º

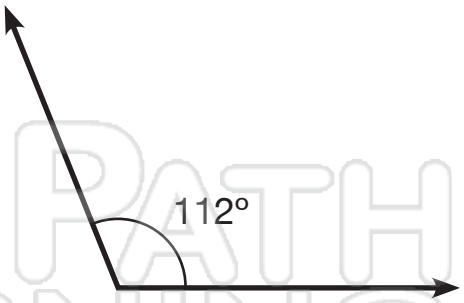

supplementary angle = 68º

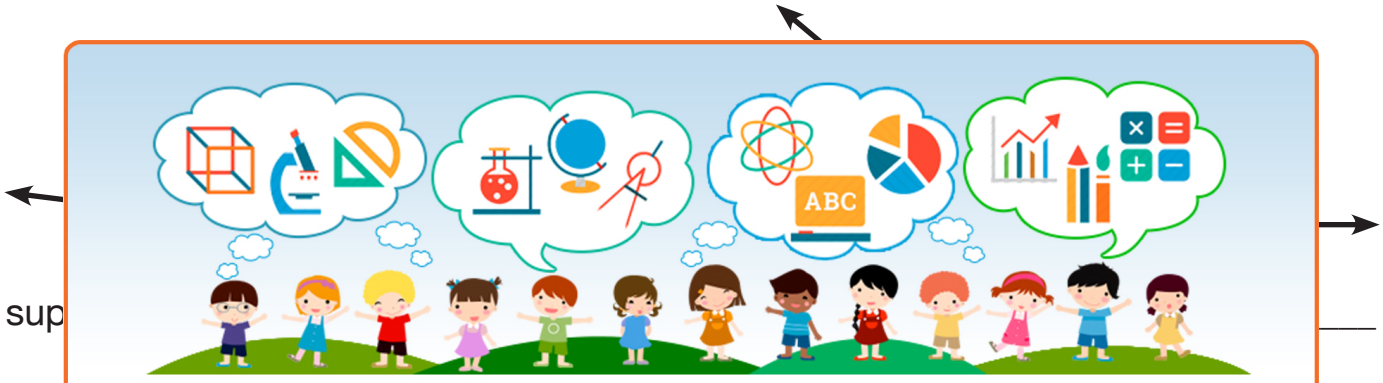

PREVIEW

Please Sign In or Sign Up to download the printable version of this worksheet

supplementary angle = 75º

supplementary angle = 49º

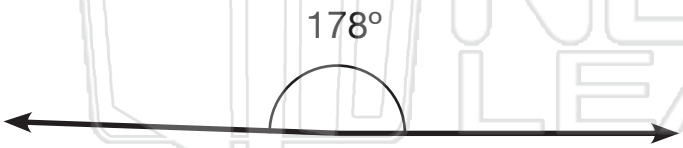

supplementary angle = 2º

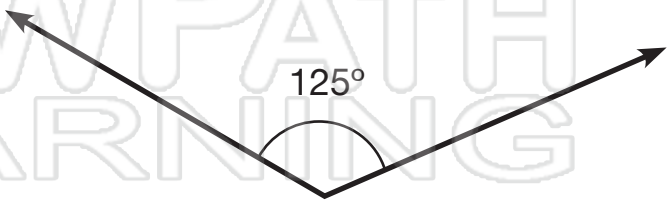

supplementary angle = 55º

© Copyright NewPath Learning. All Rights Reserved. Permission is granted for the purchaser to make copies for non-commercial educational purposes only. Visit us at www.newpathworksheets.com