Area of Triangles and Quadrilaterals

Math

Name _____ Class _____ Date _____

Match each of the following terms to its definition:

Isosceles triangle	**Area of a rectangle**	**Surface area**	**Scalene triangle**
Right triangle	**Area of a square**	**Area of a triangle**	**Equilateral triangle**

1.

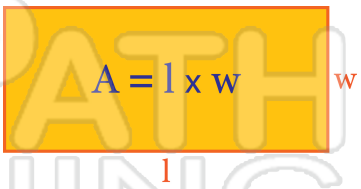

_____ - all of the space inside the shape; area (A) of a rectangle equals the length (l) times the width (w): A = l x w

2.

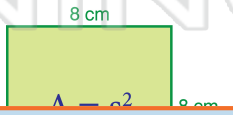

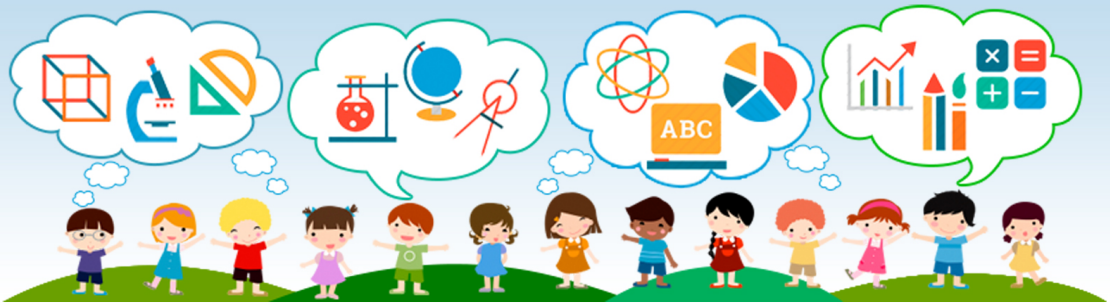

_____ - all of the space inside the shape; area (A) of a square equals the length of a side (s) times length of a side (s); A = s x s

3. _____ triang
the tr

4. _____

5. _____

PREVIEW

Please Sign In or Sign Up to download the printable version of this worksheet

6.

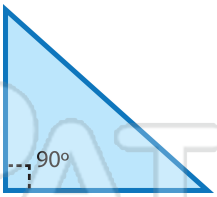

_____ - a triangle with a right angle (90 degrees)

7.

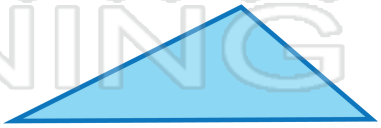

_____ - a triangle with sides of all different lengths

8.

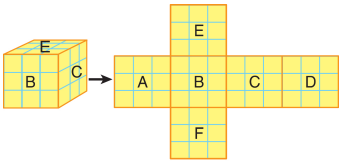

_____ - a measure of the total area that the surface of a solid object occupies; the total sum of the areas of the faces of a solid figure

Surface Area = A + B + C + D + E + F

Area of Triangles and Quadrilaterals

Math

ANSWER KEY

Match each of the following terms to its definition:

Isosceles triangle	**Area of a rectangle**	**Surface area**	**Scalene triangle**
Right triangle	**Area of a square**	**Area of a triangle**	**Equilateral triangle**

1.

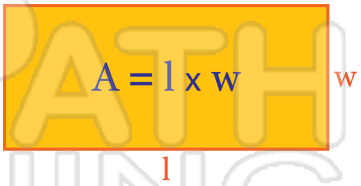

Area of a rectangle - all of the space inside the shape; area (A) of a rectangle equals the length (l) times the width (w): A = l x w

2.

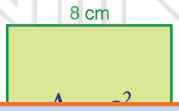

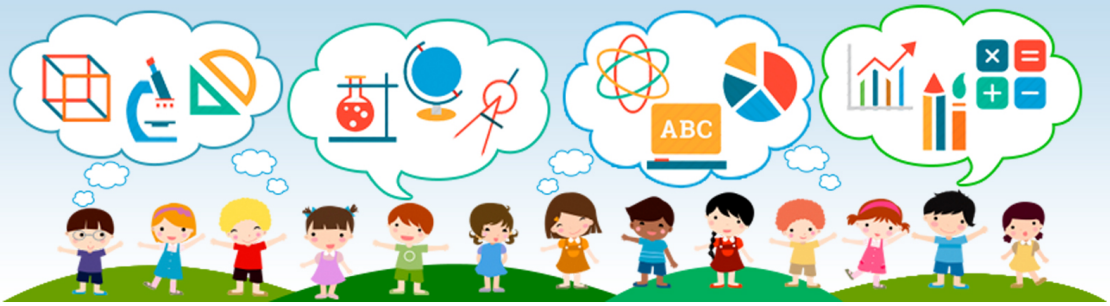

Area of a square - all of the space inside the shape; area (A) of a square equals the length of a side (s) times length of a side (s); A = s x s

3. Ar
a tria
the tr

4. Ec

PREVIEW

Please Sign In or Sign Up to download the printable version of this worksheet

5. Is
lengt

5 cm

6.

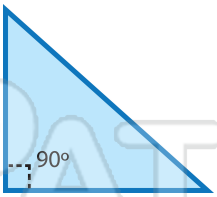

Right triangle - a triangle with a right angle (90 degrees)

7.

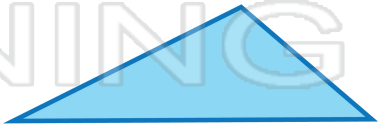

Scalene triangle - a triangle with sides of all different lengths

8.

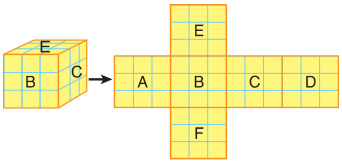

Surface area - a measure of the total area that the surface of a solid object occupies; the total sum of the areas of the faces of a solid figure

Surface Area = A+B+C+D+E+F