Shapes

Math

Name_____ Class_____ Date_____

1

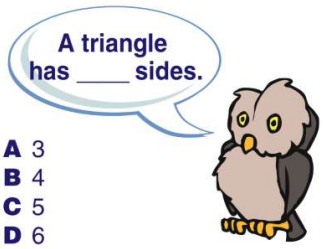

A 3
B 4
C 5
D 6

2

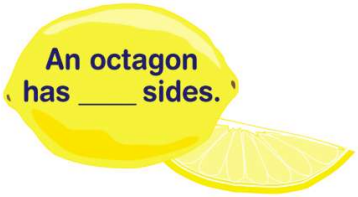

A 4
B 5
C 8
D 6

3

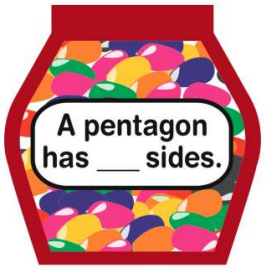

A 3
B 5
C 6
D 8

4

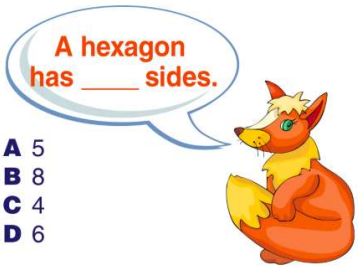

A 5
B 8
C 4
D 6

5

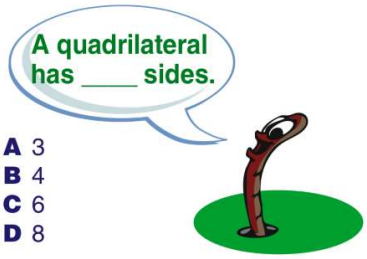

A 3
B 4
C 6
D 8

6

Figures that are the **same size** and have the **same shape** are _____ figures.

A big
B similar
C congruent
D small

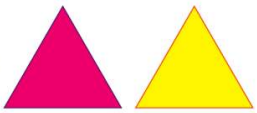

7

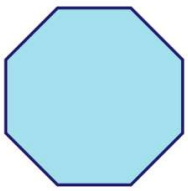

The following shape is a(n) _____.

A octagon
B pentagon
C hexagon
D quadrilateral

8

A(n) _____ has 8 sides.

A quadrilateral
B octagon
C hexagon
D pentagon

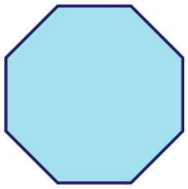

9

A _____ is a quadrilateral that has **four sides equal** in length.

A rhombus
B rectangle
C trapezoid
D parallelogram

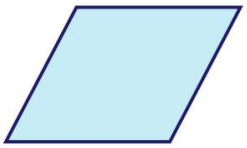

10

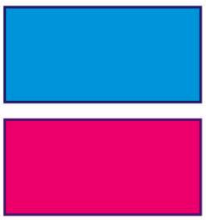

These two figures are _____.

A different
B similar
C congruent
D squares

© Copyright NewPath Learning. All Rights Reserved. Permission is granted for the purchaser to print copies for non-commercial educational purposes only. Visit us at www.NewPathWorksheets.com

Shapes

Math

Name_____ Class_____ Date_____

1

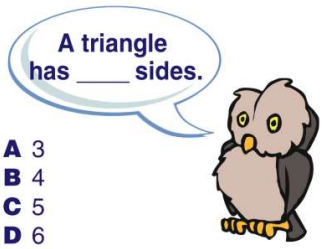

A 3
B 4
C 5
D 6

A

2

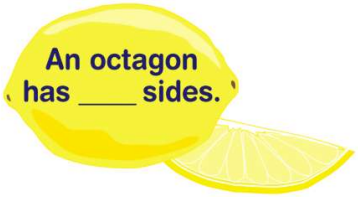

A 4
B 5
C 8
D 6

C

3

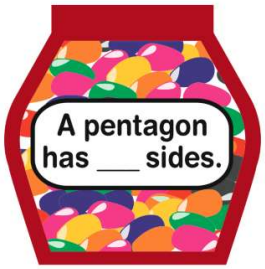

A 3
B 5
C 6
D 8

B

4

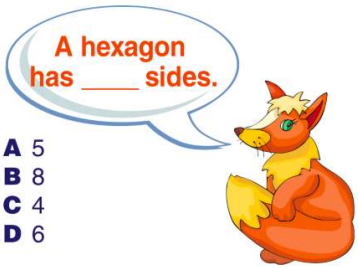

A 5
B 8
C 4
D 6

D

5

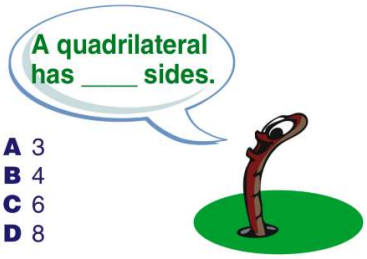

A 3
B 4
C 6
D 8

B

6

Figures that are the **same size** and have the **same shape** are _____ figures.

A big
B similar
C congruent
D small

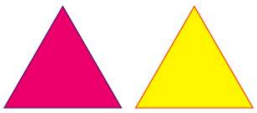

C

7

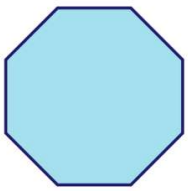

The following shape is a(n) _____.

A octagon
B pentagon
C hexagon
D quadrilateral

A

8

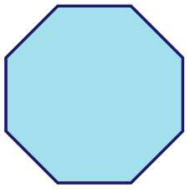

A(n) _____ has 8 sides.

A quadrilateral
B octagon
C hexagon
D pentagon

B

9

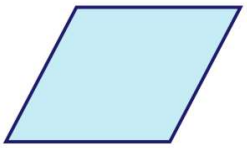

A _____ is a quadrilateral that has **four sides equal** in length.

A rhombus
B rectangle
C trapezoid
D parallelogram

A

10

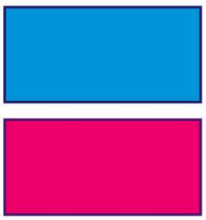

These two figures are _____.

A different
B similar
C congruent
D squares

C

© Copyright NewPath Learning. All Rights Reserved. Permission is granted for the purchaser to print copies for non-commercial educational purposes only. Visit us at www.NewPathWorksheets.com