Fractions and Decimals

Math

Name _____ Date _____

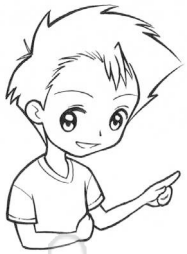

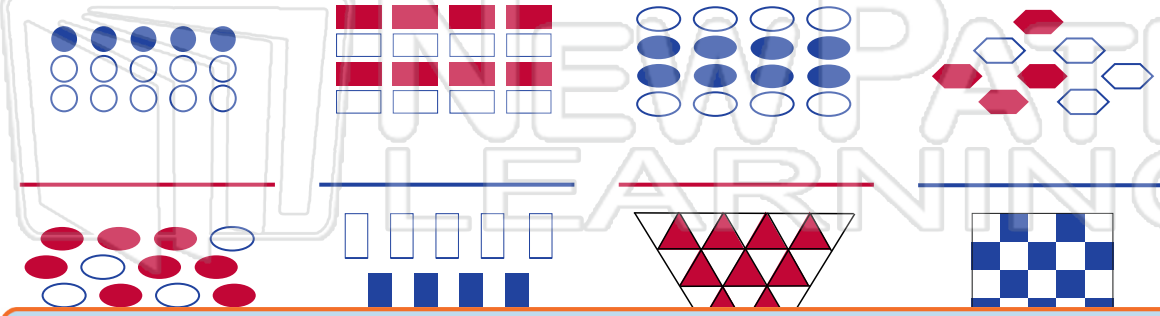

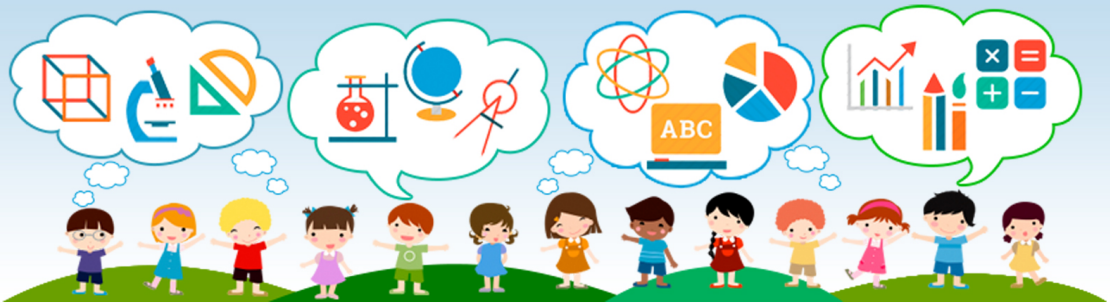

Look at each group. Write how much of each group is shaded. Is it less than 1/2, 1/2, or more than 1/2?

Is it shaded

less than $\frac{1}{2}$

$\frac{1}{2}$

more than $\frac{1}{2}$

PREVIEW

Please Sign In or Sign Up to download the printable version of this worksheet

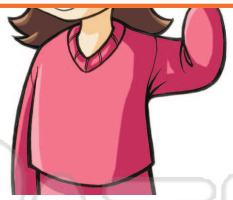

$\frac{1}{2}$ of **14** is _____

$\frac{1}{2}$ of **30** is _____

$\frac{1}{2}$ of **18** is _____

$\frac{1}{2}$ of **40** is _____

$\frac{1}{2}$ of **10** is _____

$\frac{1}{2}$ of **50** is _____

$\frac{1}{2}$ of **24** is _____

$\frac{1}{2}$ of **32** is _____

$\frac{1}{2}$ of **16** is _____

$\frac{1}{2}$ of **100** is _____

$\frac{1}{2}$ of **60** is _____

$\frac{1}{2}$ of **90** is _____

$\frac{1}{2}$ of **28** is _____

$\frac{1}{2}$ of **80** is _____

$\frac{1}{2}$ of **70** is _____

$\frac{1}{2}$ of **38** is _____

NEW PATH LEARNING

Fractions and Decimals - Answer Key

Math

Name _____ Date _____

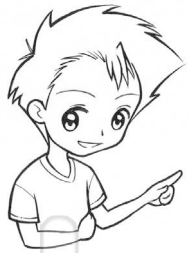

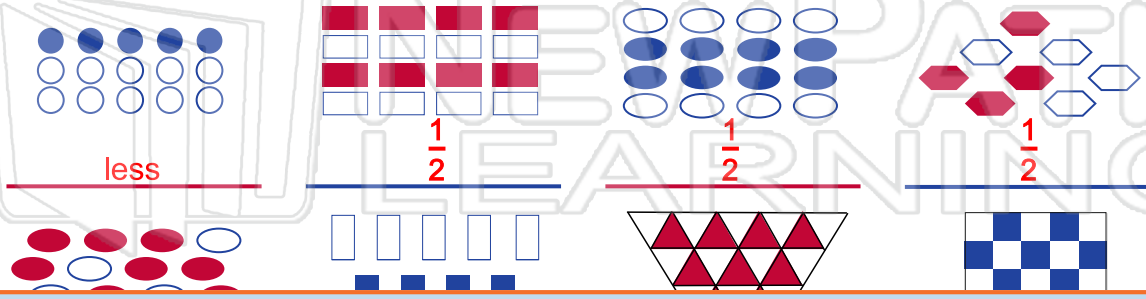

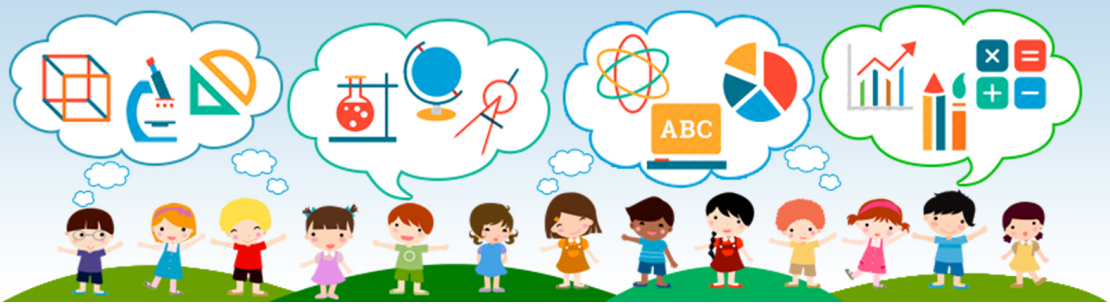

Look at each group. Write how much of each group is shaded. Is it less than 1/2, 1/2, or more than 1/2?

Is it shaded

less than $\frac{1}{2}$

$\frac{1}{2}$

more than $\frac{1}{2}$

PREVIEW

Please Sign In or Sign Up to download the printable version of this worksheet

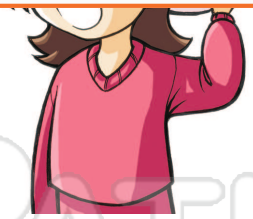

$\frac{1}{2}$ of **14** is 7

$\frac{1}{2}$ of **30** is 15

$\frac{1}{2}$ of **18** is 9

$\frac{1}{2}$ of **40** is 20

$\frac{1}{2}$ of **10** is 5

$\frac{1}{2}$ of **50** is 25

$\frac{1}{2}$ of **24** is 12

$\frac{1}{2}$ of **32** is 16

$\frac{1}{2}$ of **16** is 8

$\frac{1}{2}$ of **100** is 50

$\frac{1}{2}$ of **60** is 30

$\frac{1}{2}$ of **90** is 45

$\frac{1}{2}$ of **28** is 14

$\frac{1}{2}$ of **80** is 40

$\frac{1}{2}$ of **70** is 35

$\frac{1}{2}$ of **38** is 19